Paper Reference 9MT0/03
Pearson Edexcel
Level 3 GCE

Music Technology

Advanced

COMPONENT 3: Listening and analysing

Diagram Booklet

In the boxes below, write your name, centre number and candidate number.

Surname					
Other names					
Centre Number					
Candidate Number					

X70768A

Pearson

INSTRUCTIONS

There may be spare copies of some diagrams in case you need them.

THIS DIAGRAM BOOKLET MUST BE RETURNED WITH THE QUESTION PAPER AT THE END OF THE EXAMINATION.

Contents

Page

SECTION A

4 Question 1(a)

5 Question 1(a) (Spare copy)

6 Question 3(a)

7 Question 3(a) (Spare copy)

8 Question 3(f)

9 Question 4(b)

10 Question 4(b) (Spare copy)

Question 1(a)

Arpeggiated bass synth

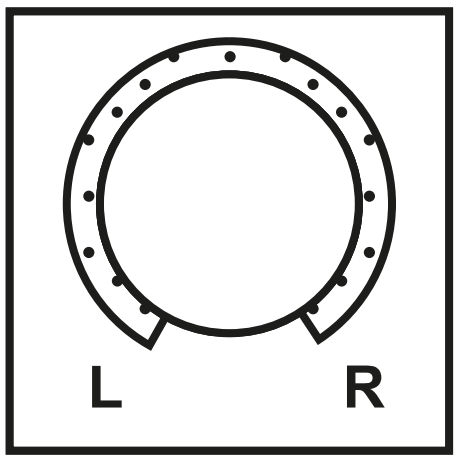

(0:00–0:02)

Claps

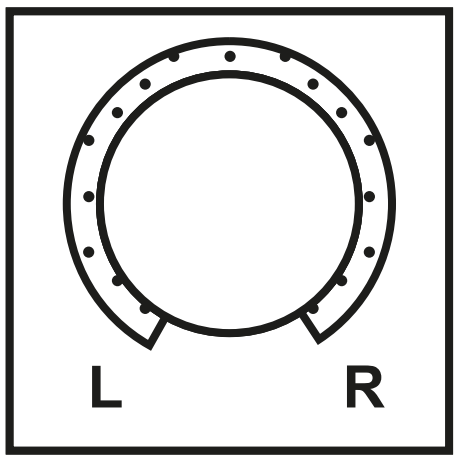

(0:08–0:22)

Hi–hats

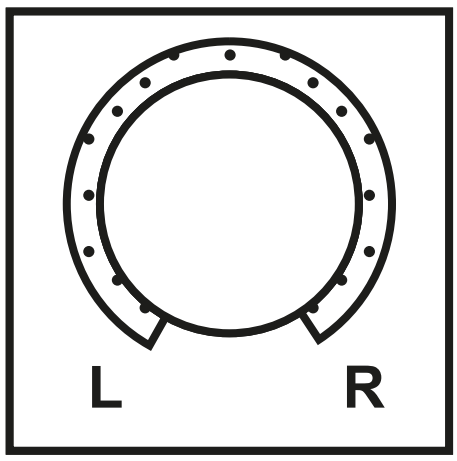

(0:03–0:22)

Question 1(a)

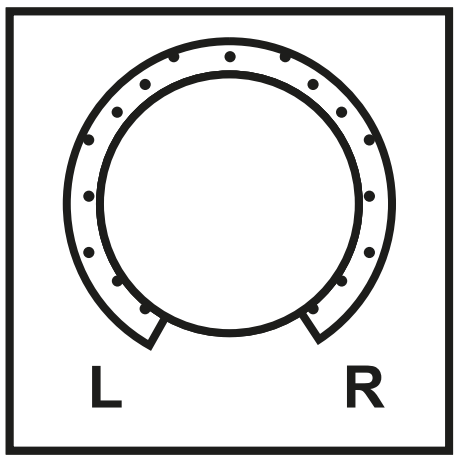

Arpeggiated bass synth
(0:00–0:02)

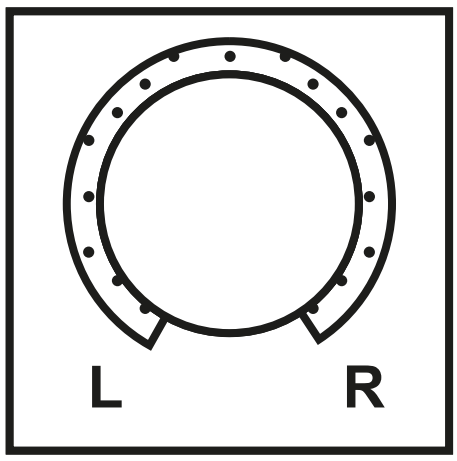

Claps
(0:08–0:22)

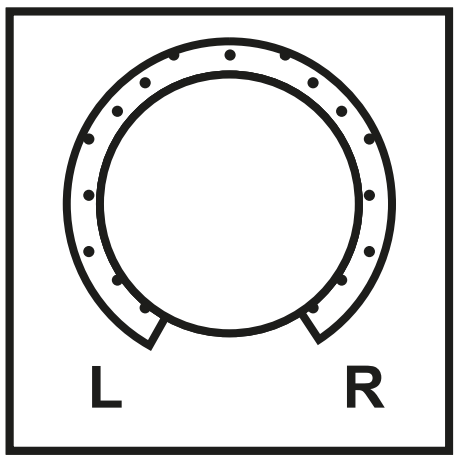

Hi–hats
(0:03–0:22)

Question 3(a)

Rate in Hz	
Feedback %	

Question 3(a)

Rate in Hz	
Feedback %	

Question 3(f)

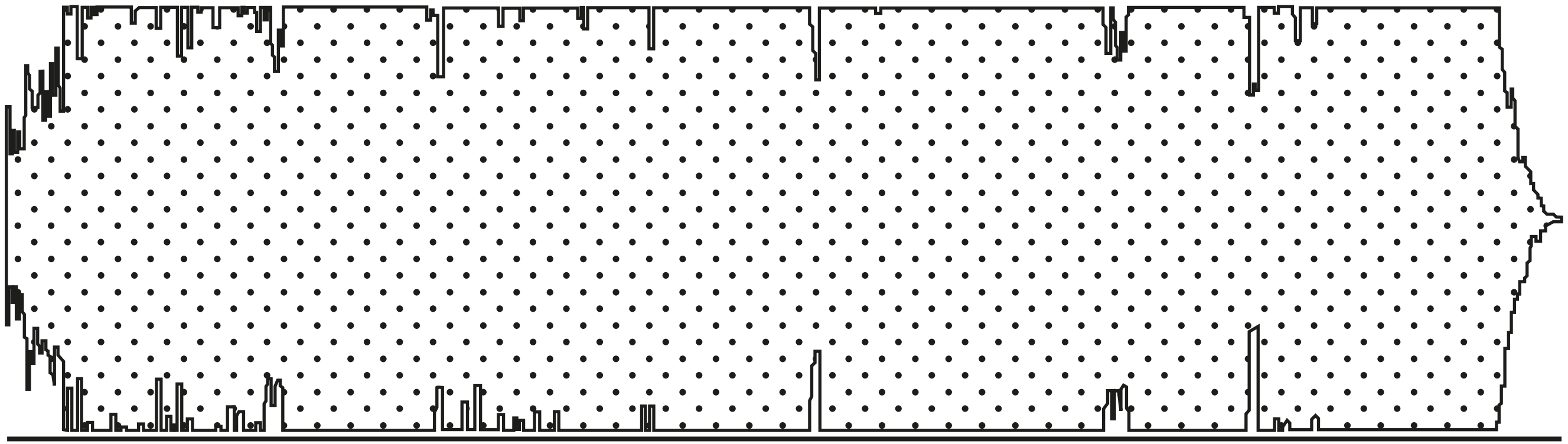

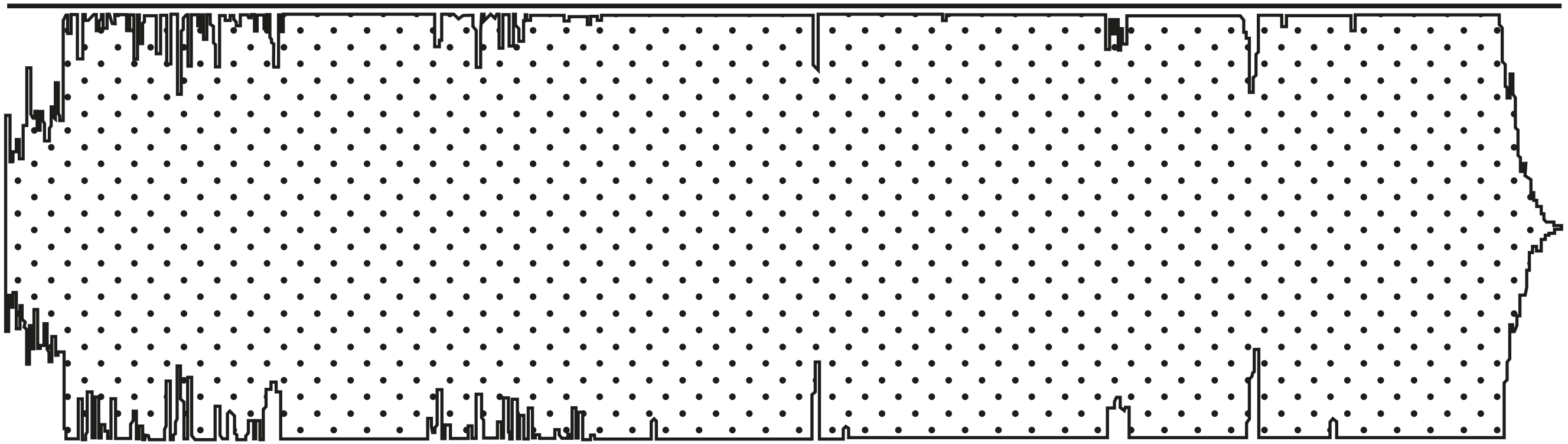

Question 4(b)

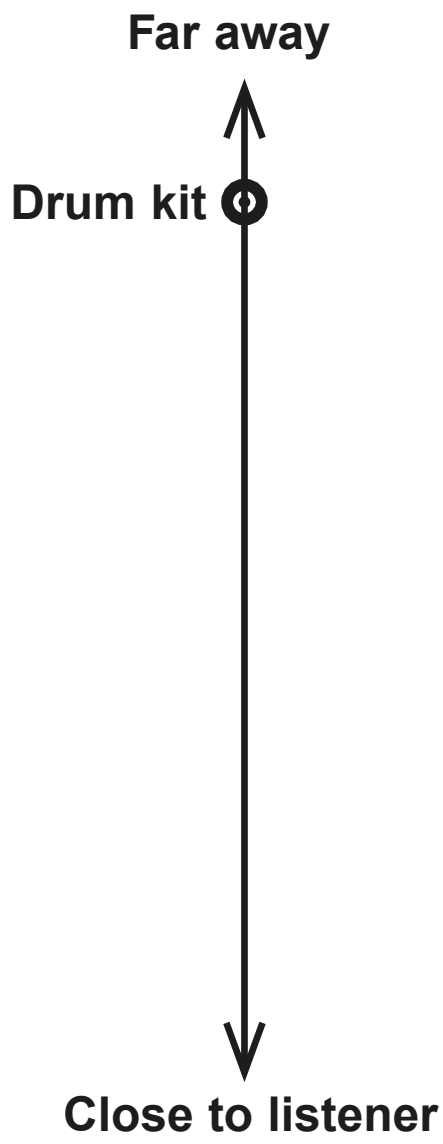

Question 4(b)

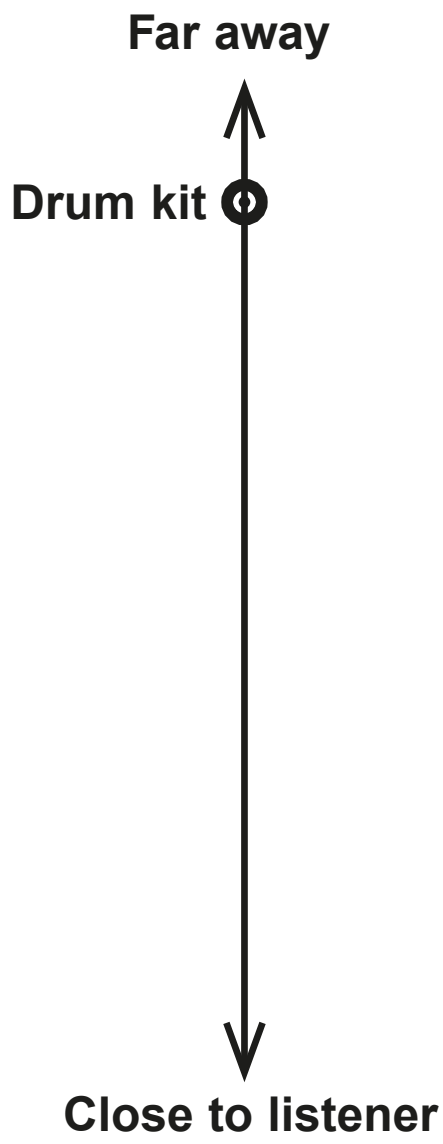